Problema916: Nombra los siguientes alquenos:

a) 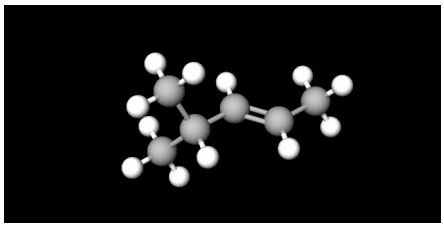	b) 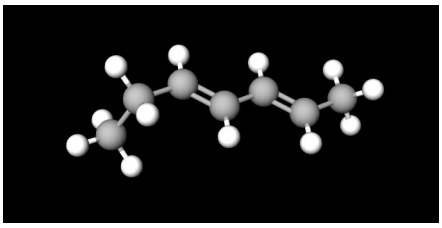
c) 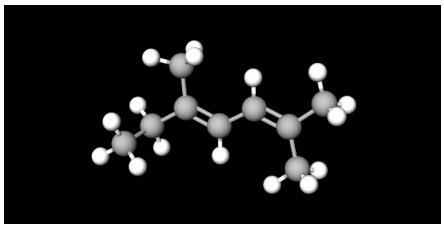	d) 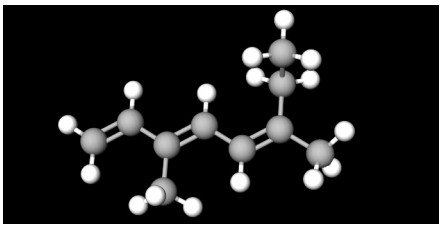
e) 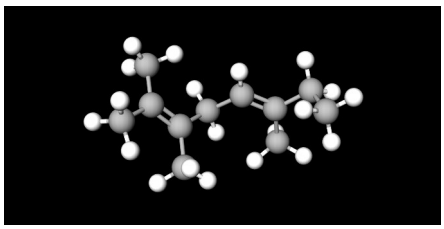	f) 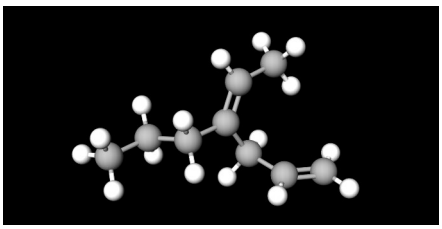

a) $CH_3-\underset{\underset{CH_3}{|}}{CH}-CH=CH-CH_3$ 4-metil-pent-2-eno

b) $CH_3-CH_2-CH=CH-CH=CH-CH_3$ Hepta-2,4-dieno

c) $CH_3-CH_2-\underset{\underset{CH_3}{|}}{CH}=CH-CH=\underset{\underset{CH_3}{|}}{C}-CH_3$ 2,5-dimetilhepta-2,4-dieno

d) $CH_2=CH-\underset{\underset{CH_3}{|}}{C}=CH-CH=\underset{\underset{CH_3}{|}}{C}-CH_2-CH_3$ 3,6-dimetilocta-1,3,5-trieno

e) $CH_3-\underset{\underset{CH_3}{|}}{\overset{\overset{CH_3}{|}}{C}}=C-CH_2-CH=\underset{\underset{CH_3}{|}}{C}-CH_2-CH_3$ 2,3,6-trimetilocta-2,5-dieno

f) $CH_2{=}CH{-}CH_2{-}C{=}CH{-}CH_3$ 4-propilhexa-1,4-dieno

$$\begin{array}{l} CH_2{=}CH{-}CH_2{-}C{=}CH{-}CH_3 \\ \qquad\qquad\qquad\quad | \\ \qquad\qquad\qquad\quad CH_2{-}CH_2{-}CH_3 \end{array}$$